Document No : UniKL MFI_SD_AC41
Revision No: 02
Effective Date: 01 December 2008

CONFIDENTIAL

SET A

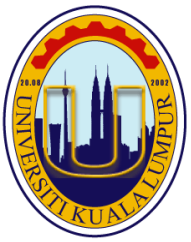

UNIVERSITI KUALA LUMPUR
Malaysia France Institute

FINAL EXAMINATION

SEPTEMBER 2014 SESSION

SUBJECT CODE	:	**FFD36103**
SUBJECT TITLE	:	**CNC TURRET PUNCHING PROGRAMMING**
LEVEL	:	**DIPLOMA**
TIME / DURATION	:	**2.00 PM – 4.30 PM (2.5 HOURS)**
DATE	:	**29 DECEMBER 2014**

INSTRUCTIONS TO CANDIDATES

---

1. **Please read the instructions given in the question paper CAREFULLY.**
2. **This question paper is printed on both sides of the paper.**
3. **Please write your answers on the answer booklet provided.**
4. **Answer should be written in blue or black ink except for sketching, graphic and illustration.**
5. **This question paper consists of TWO (2) sections. Section A and B. Answer ALL questions.**
6. **Answer all questions in English.**
7. **G- Code table is appended.**

THERE ARE 6 PAGES OF QUESTIONS AND 1 PAGE OF G-CODE TABLE EXCLUDING THIS PAGE.

SECTION A (Total: 30 marks)

INSTRUCTION: Answer all questions.
Please use the answer booklet provided.

Question 1

(a) Write **FOUR (4)** steps in the programming procedures?

(4 marks)

(b) What is the function of *Air Regulator* in the Turret punching machine?

(2 marks)

(c) Describe what will happen when '*Q'* is equal to ' 0' in Nibbling Arc (G68) in G code programming

(2 marks)

(d) Give **TWO (2)** functions of the ' *MANUAL*' Mode in the Turret punching programming

(2 marks)

Question 2

(a) Why we must be doing '*origin position'* before starting and running the machine?

(2 marks)

(b) Write **FOUR (4)** assembly parts for the Punch assembly set at the B station.

(2 marks)

(c) List **FOUR (4)** types of standard cutting tool shapes in Turret Punching machine

(2 marks)

(d) What is the meaning of *dead zone* and why must we start a program at least 50 mm from the Y axis reference point in the programming?

(2 marks)

Table 1: Die clearance data

MATERIAL THICKNESS	MILD STEEL	ALUMINIUM	STAINLESS
0.6-1.0mm	0.10 -0.15 mm	0.10-0.15 mm	0.15-0.20 mm
1.25-1.5 mm	0.2 -0.3 mm	0.20-0.25 mm	0.25-0.35 mm
2.0-2.5 mm	0.35 -0.45 mm	0.30-0.40 mm	0.45-0.55 mm
3 mm	0.5 -0.6 mm	0.45-0.50 mm	0.60-0.70 mm
4 mm	0.7 -0.8 mm	0.60 -0.70 mm	0.80 - 0.90 mm
5 mm	0.8 - 1.0 mm	0.80 -0.90 mm	1.00 -1.15 mm
6 mm	1.0 -1.2 mm	0.90 -1.00 mm	1.10 -1.30 mm

(e) From the table 1 above give two (2) conclusions that we can write from relation type of material and material thickness.

(2 marks)

Question 3

'*The required force to punch the worksheet must not exceed the force of Turret punching machine in Arcade 210'.* With this statement, calculate the equivalent tonnage to the problem below.

a) Determine the tonnage that is needed to punch a rectangular hole of the size of 20 mm x 20 mm on a stainless steel plate with a thickness of 3 mm and a shearing strength of 60 kg/mm^2. Show your calculations.

(5 marks)

b)

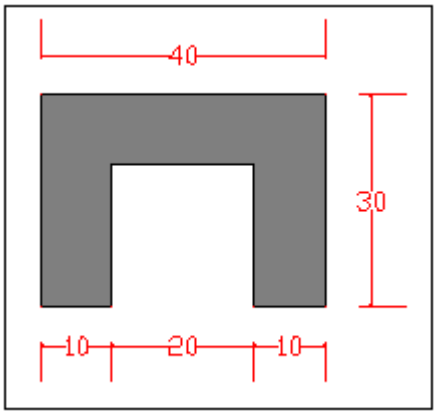

Figure 1: ‘C’ Shape

(5 marks)

Determine the tonnage that is needed to punch 'C' shape in **Figure 1** on a mild steel plate with a thickness of 5 mm and a shearing strength of 40 kg/mm^2. Show your calculations.

SECTION B (Total: 70 marks)

INSTRUCTION: Answer 2 (two) questions only

Please use the answer booklet provided

Question 1

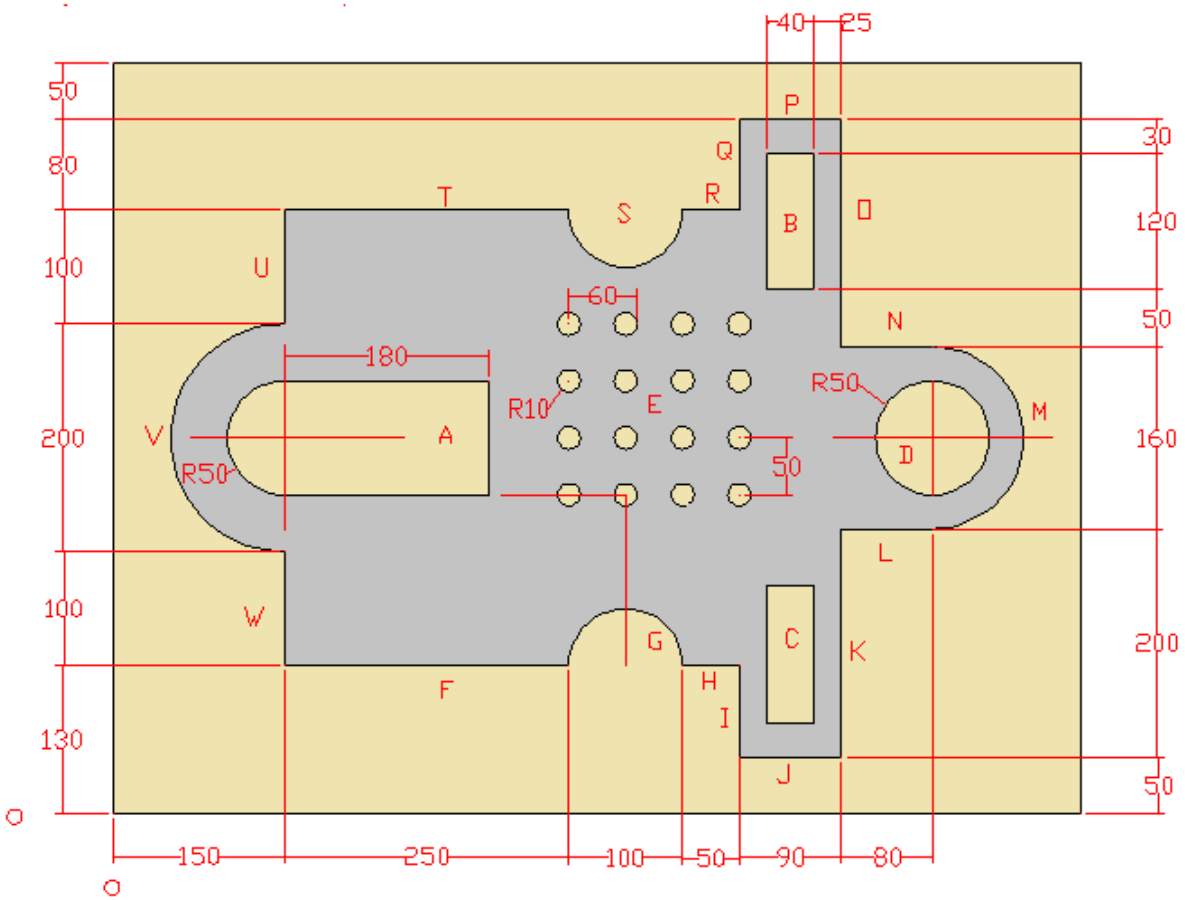

Figure 2: Bracket of door cabinet

(35 marks)

The G –Code program that you write must follow the sequence number. You are given the following tools;

a) Round tool diameter 10 mm T2 ;
b) Round tool diameter. 20 mm T10 ;
c) Square tool 20 x 20 mm T18 ;
d) Rectangle tool 30 x 3mm T5; (Auto-index)

From the above information, write a G-Code program for the drawing in Figure 2;

Question 2

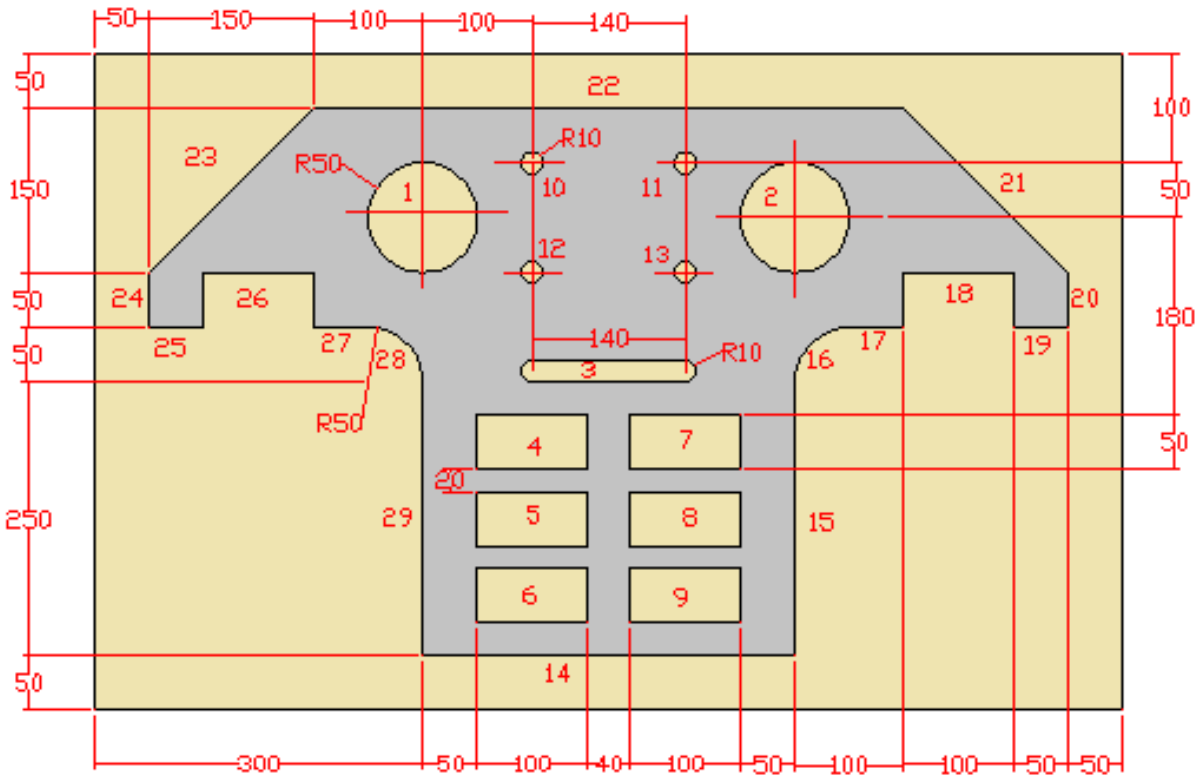

Figure 3: Bracket of plate

(35 marks)

The G –Code program that you write must follow the sequence number. You are given the following tools;

a) Round tool diameter 10 mm T2 ;
b) Round tool diameter 20 mm T10 ;
c) Square tool 20 x 20 mm T18 ;
d) Rectangle tool 3 x 30 mm T5; (Auto-index)

From the above information, write a G-Code program for the drawing in Figure 3;

Question 3

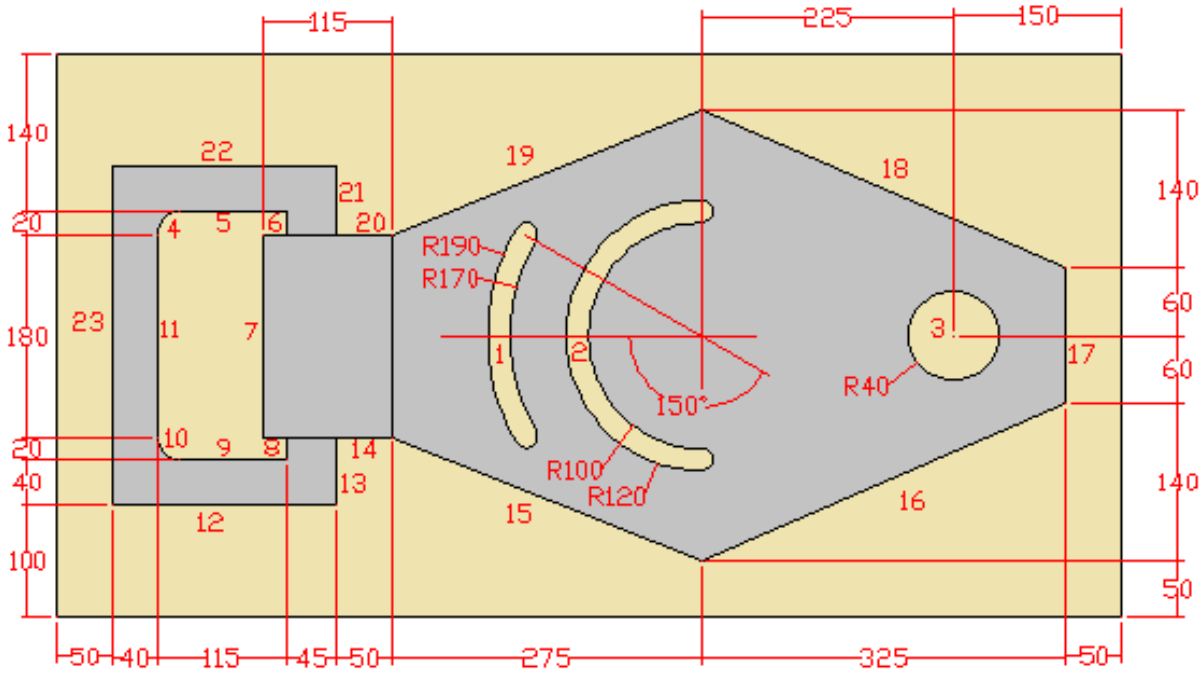

Figure 4: Bracket of plate

(35 marks)

The G –Code program that you write must follow the sequence number. You are given the following tools;

a) Round tool diameter 10 mm T2;
b) Round tool diameter 20 mm T10;
c) Square tool 20 x 20 mm T19 ;
d) Rectangle tool 3 x 30 mm T5; (Auto-index)

From the above information, write a G-Code program for the drawing in Figure 4;

END OF THE QUESTION